1ねんせい

さくらんぼけいさん ひきざん ステップ３（２）

ねん　　くみ　なまえ

(1) 11-6=

(2) 14-5=

(3) 18-9=

(4) 15-9=

(5) 12-5=

(6) 16-8=

(7) 13-5=

(8) 11-4=

(9) 15-6=

(10) 12-3=

(11) 17-8=

(12) 13-6=

(13) 14-6=

(14) 16-7=

(15) 13-9=

(16) 12-8=

幼児・小学生・中学生向けの無料学習プリントサイト 学習プリント.com

このプリントはウェブサイトで無料ダウンロードできます　http:// 学習プリント .com